Barramurra
Public School

Learning from Home Package

Week 10 Term 3

YEAR ONE

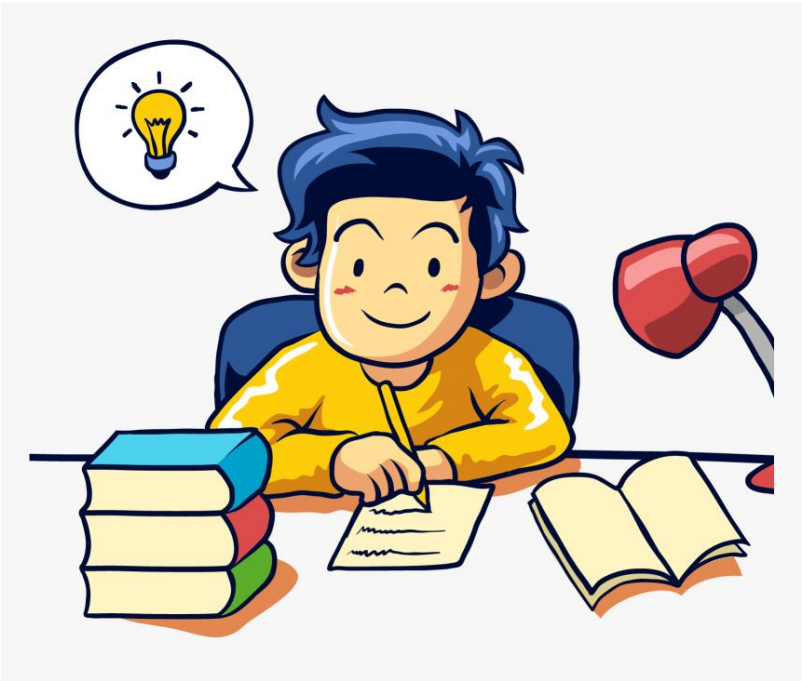

CONTENTS

Home Learning Matrix

Monday Activities

Tuesday Activities

Wednesday Activities

Thursday Activities

Friday Activities

Home Learning Matrix - Term 3 Week 10

Stage 1

Activities can be completed digitally on the Seesaw app or as a hard copy and uploaded as an image to Seesaw

	Monday	Tuesday	Wacky Wednesday	Thursday	Friday
Learning Warm Up	Complete your learning warm up on Seesaw or in your booklet.	Complete your learning warm up on Seesaw or in your booklet.	Complete your learning warm up on Seesaw or in your booklet.	Complete your learning warm up on Seesaw or in your booklet.	Complete your learning warm up on Seesaw or in your booklet.
Zoom		**Class Zoom** zoom 10:30am			**Class Zoom** zoom 10:30am
Reading	**Reading** **Visual Literacy** **Short Film Mystery** 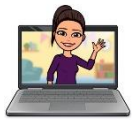 Check out Miss Fedda's video on Seesaw or ask your teacher for the direct link. Then upload your work on Seesaw or send to your teacher via Seesaw message function. REC	**Reading** **Visual Literacy** **Let's look at pictures!** 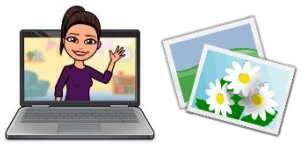 Check out Miss Fedda's video on Seesaw or ask your teacher for the direct link. Complete the activity on Seesaw or in your booklet. REC	**Teacher for a Day** **Assignment** 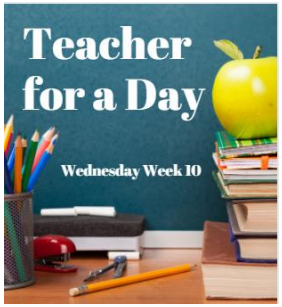 Follow the steps in your booklet or on Seesaw to complete your assignment	**Reading** **Visual Literacy** **Short film** 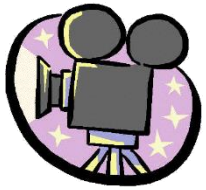 Check out the short film on Seesaw or ask your teacher for the direct link. Then complete the activity on Seesaw or in your booklet.	**Reading** **Visual Literacy** **Short film** 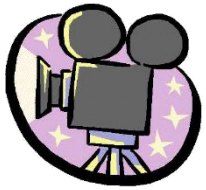 Check out the short film on Seesaw or ask your teacher for the direct link. Then complete the activity on Seesaw or in your booklet.
Writing	**Writing** **Synonyms** 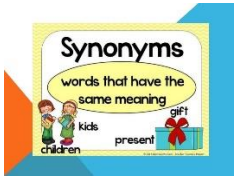 Complete the activity on Seesaw or in your booklet REC	**Writing** **Synonyms** 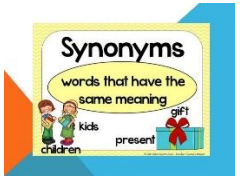 Complete the activity on Seesaw or in your booklet	**Teacher for a Day** **Assignment** 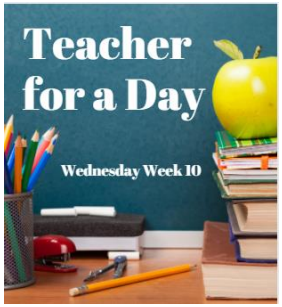 	**Writing** **Antonyms** 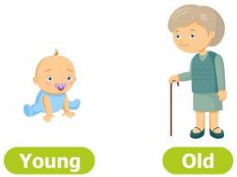 Complete the activity on Seesaw or in your booklet REC	**Writing** **Fun Friday** 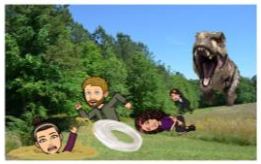 Complete the activity on Seesaw or in your booklet

	Monday (cont.)	Tuesday (cont.)	Wacky Wednesday	Thursday (cont.)	Friday (cont.)
Maths	**Maths Assessment** 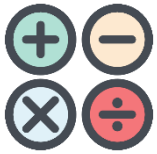 Complete the activity on Seesaw or in your booklet.	**Maths Assessment** 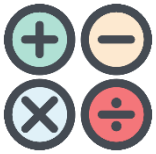 Complete the activity on Seesaw or in your booklet.	**Teacher for a Day Assignment** 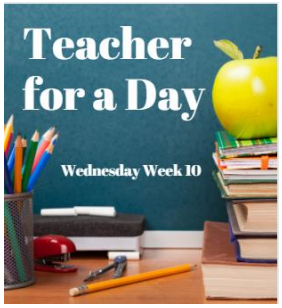 Follow the steps in your booklet or on Seesaw to complete your assignment	**Maths Assessment** 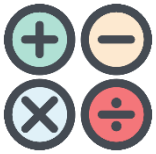 Complete the activity on Seesaw or in your booklet.	**Maths Assessment** 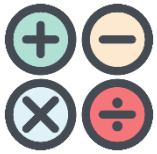 Complete the activity on Seesaw or in your booklet.
Other KLAs	**PD/H/PE Assessment** 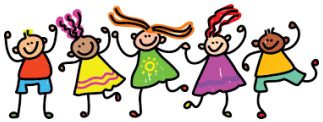 Complete the activity on Seesaw or in your booklet.	**Geography Assessment** 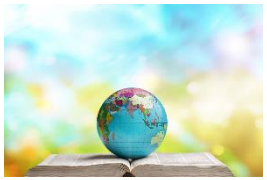 Complete the activity on Seesaw	**Teacher for a Day Assignment** 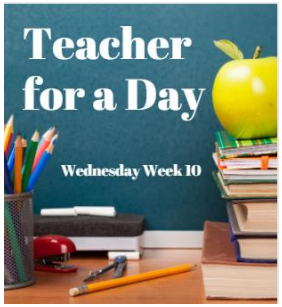	**Physical Education Learn to Juggle** 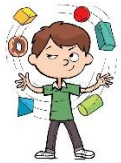 Complete the activity on Seesaw or in your booklet.	**CAPA Art and Nature** 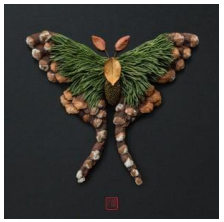 Complete the activity on Seesaw or in your booklet
Additional <u>Optional</u> Activities	**Reading Eggs/Fast Phonics (Online English)** Log on to Reading Eggs and complete the tasks set by your teacher! Your teacher will be able to see when these have been completed. You can also explore and play when you have done any assigned tasks. **Prodigy (Online Maths)** Log on to Prodigy and complete the tasks set by your teacher! Your teacher will be able to see when these have been completed. You can also explore and play when you have done any assigned tasks. **Outdoor Physical Activity and Play** Teachers will post some ideas for things you can do each day on Seesaw. You could post a picture or video of yourself getting out and getting active. **Department of Education - Learning from Home Resources** https://education.nsw.gov.au/teaching-and-learning/learning-from-home/learning-at-home				

MONDAY

What's Planned Today?

Reading

Writing

Maths

PD/H/PE

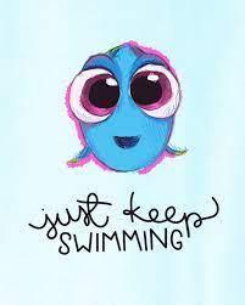

Boggle

o	g	r	s
p	e	o	c
a	t	r	w
s	i	e	m

For your learning warm up today, we are going to play boggle.

Use the letters on the boggle board to make as many words as you can.

For an tricker challenge, you can try to make words by only using letters that are touching each other.

Put your words here

I made _____ words.

Maths Word Problem of the Day!

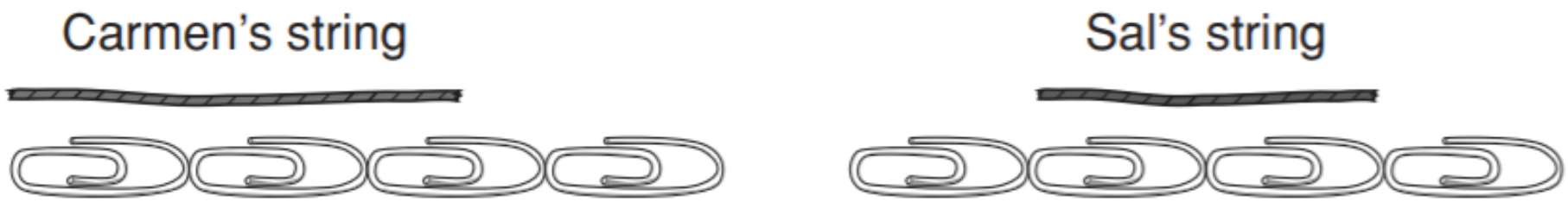

C Circle important numbers.

U Underline the question.

B Box any maths action words.

E Evaluate the steps to take.

S Solve and check. (Does it make sense?)

Carmen and Sal each had a piece of string.

They measured their strings using paperclips.

Which of these statements is true?

- ◯ Carmen's string is longer than Sal's string.
- ◯ Carmen's string is shorter than Sal's string.
- ◯ Carmen's string is the same length as Sal's string.

Stage 1 Reading

Week 10 Monday

Short Film Mystery

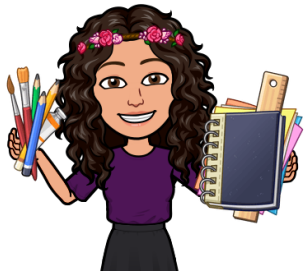

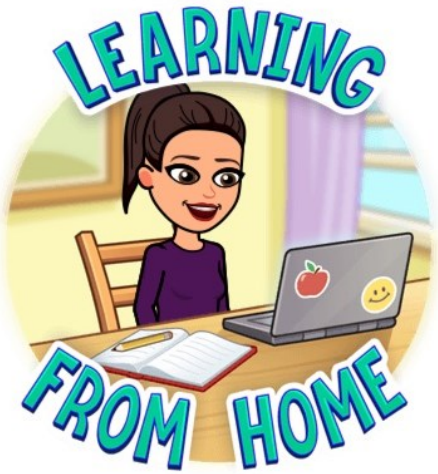

Watch Miss Fedda's video on Seesaw WHILE completing this activity.

If you cannot access Seesaw, please contact your child's teacher for access to an alternate link.

You will need a piece of paper and a pencil for this activity.

You activity will be to make some predictions and answer some questions while you follow along with Miss Fedda's video.

When you are finished, upload a photo of your work to your teacher on Seesaw.

If you are completing this activity in the paper pack, send your picture to your teacher via the message function on Seesaw
OR
upload to Seesaw

Stage 1 Reading ~ Week 10 Monday

Short Film Mystery

You can use this piece of paper as your work paper WHILE watching Miss Fedda's video.

Writing Week 10

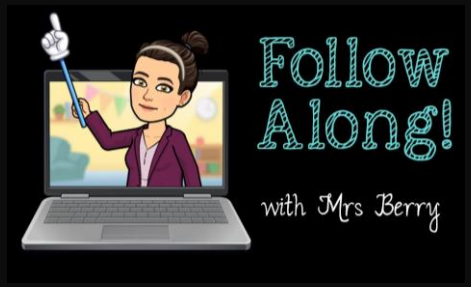

Monday - Synonyms

Learning Intention
I am learning about what synonyms are and why they are important

Success Criteria
- ❑ I can participate in the video lesson and match synonyms together
- ❑ I can use a thesaurus

Part of this lesson has been recorded. Please head to Seesaw to view the lesson video or ask your teacher for an alternate link

REC

Use this thesaurus website to find words that mean the same as these 'boring' words
https://www.collinsdictionary.com/dictionary/english-thesaurus

said

bad

nice

Maths Assessment – Monday Week 10

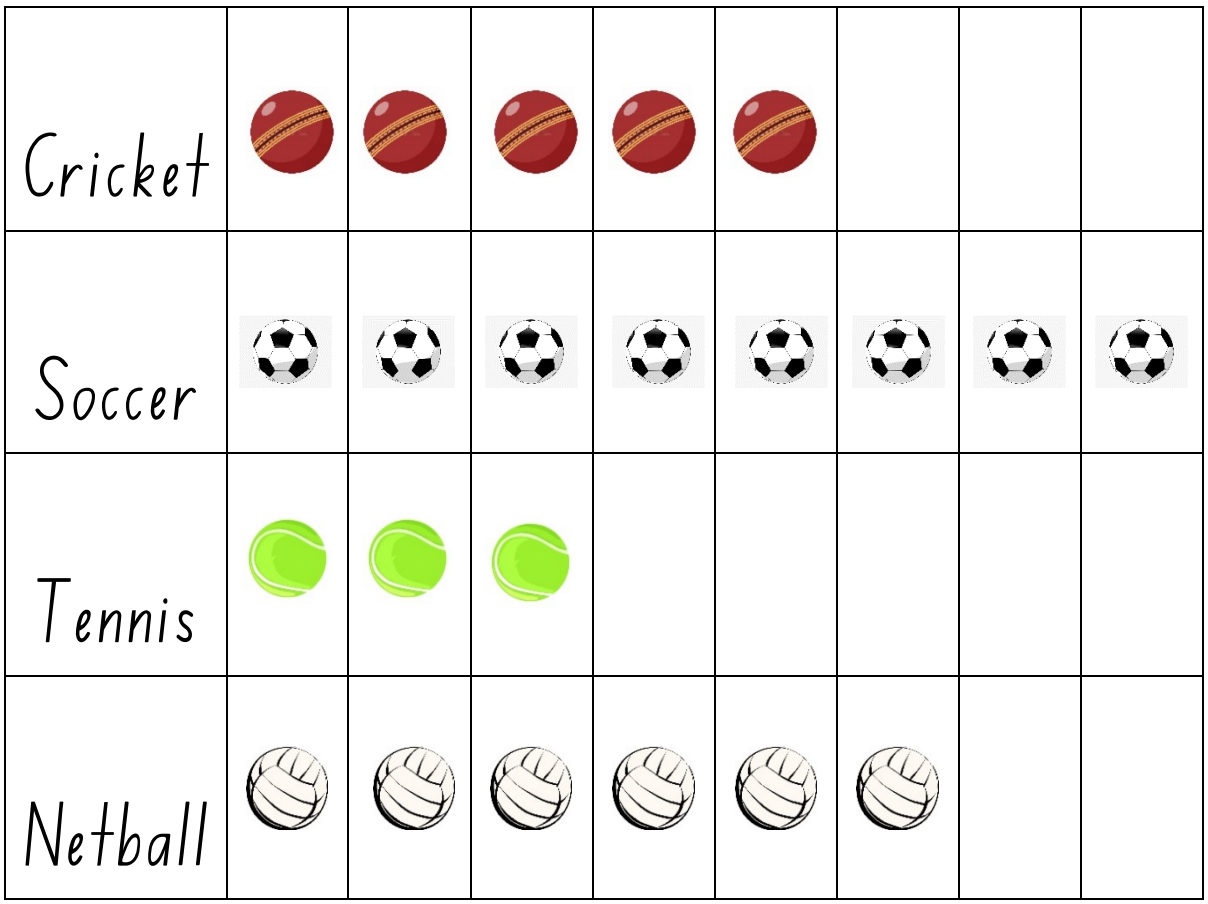

Each person in a class was asked what their favourite sport was. The picture graph below shows their responses.

Each ball = one person's response

1. What was the most popular sport in the class? _____
2. How many students picked tennis as their favourite sport? _____
3. What was the least popular sport? _____
4. What was the second most popular sport? _____
5. How many people like netball and tennis? _____
6. How many people pick soccer as their favourite sport? _____

Count the number of responses for each choice in the picture graph and write them below using tally marks.

Cricket	
Soccer	
Tennis	
Netball	

Continue the patterns below:

1.

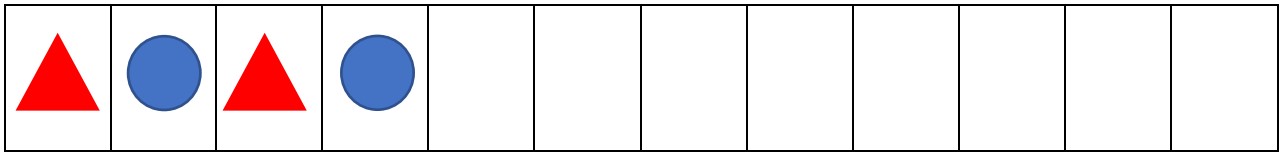

2.

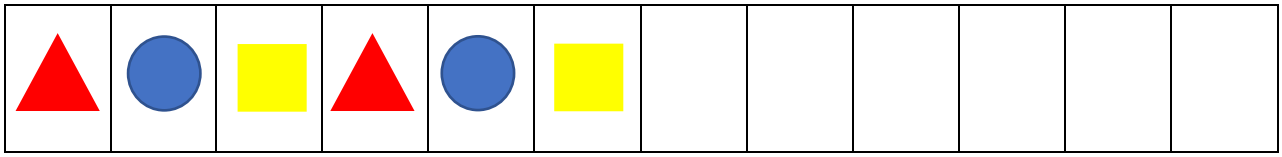

3.

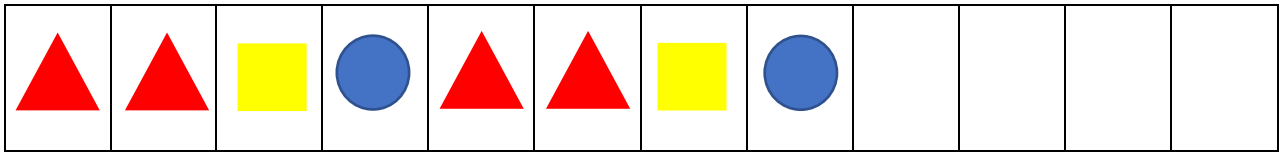

4.

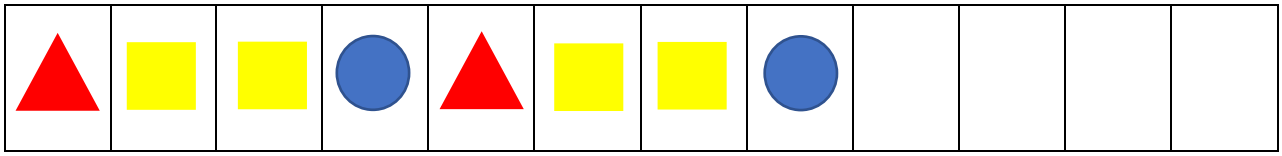

Stage 1 - Week 10 PDHPE

Emotions

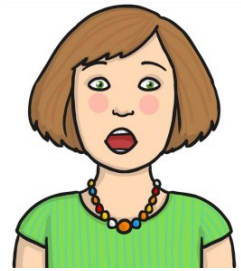

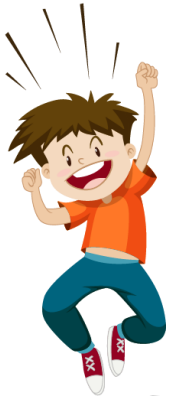

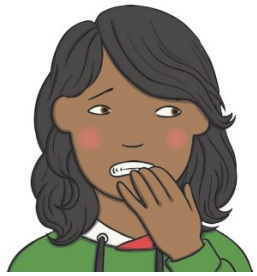

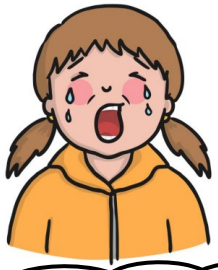

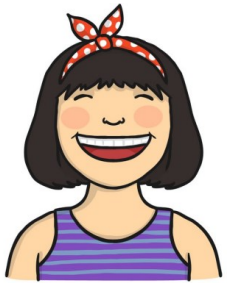

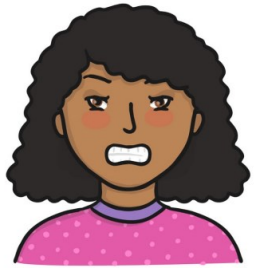

Use the word bank to label the faces with the matching emotion.

happy angry sad excited scared surprised

Stage 1 - Week 10 PDHPE

Friendship

Are these scenarios true or false? Colour in or circle the correct one.

A good friend is polite and kind. They care and support you.	true	false
A good friend takes the toy off their friend when they want a turn.	true	false
A good friend hits and yells to ask their friends to play.	true	false
A good friend takes turns talking and listening to their friends.	true	false
A good friend laughs and walks away when their friend falls over.	true	false

Circle the words that make someone a kind and positive person and friend?

caring tall pretty hair respectful does not share

invites others to play honest listens to others Says please and thankyou

uses mean words uses kind words hits others

ignores others helps others loving heart cool shoes

Stage 1 - Week 10 PDHPE

Belonging

Read or Listen to these scenarios, then answer the questions.

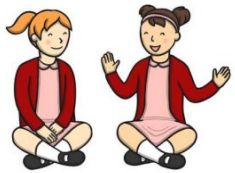

Nancy and her friend were taking turns throwing and catching the ball at lunch. Nancy noticed that Sara from her class was sitting by herself and looked sad. Nancy asked Sara if she wanted to play with them. Sara smiled. She joined in and they took turns.

How does Sara feel now?

How was Nancy being a good friend? What did she do?

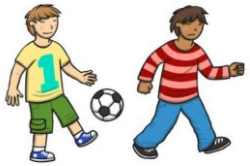

The kids playing soccer at lunch told James that he could not play because he was not good at kicking goals.

James ran off and sat under a tree. He pulled his hat down so that no one would know he was crying.

How does James feel?

How could you be a good friend to James after this happened?

TUESDAY

What's Planned Today?

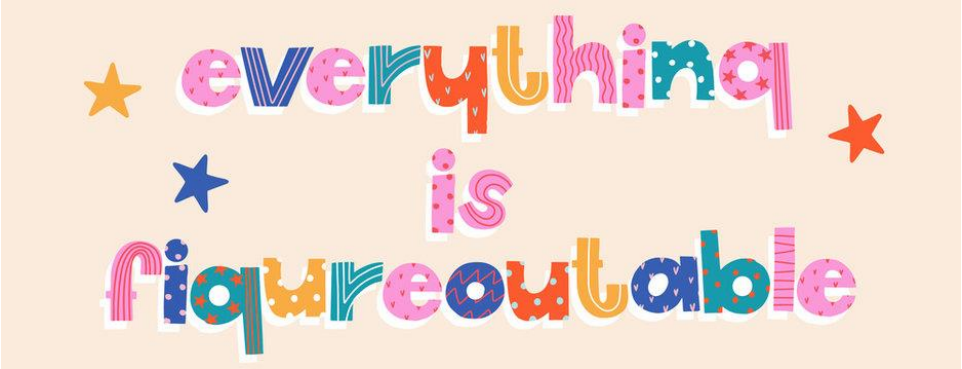

Reading

Writing

Maths

Geography

Boggle

z	l	a	t
n	e	i	m
i	h	r	p
w	t	o	s

For your learning warm up today, we are going to play boggle.

Use the letters on the boggle board to make as many words as you can.

For an tricker challenge, you can try to make words by only using letters that are touching each other.

Put your words here

I made _____ words.

Maths Word Problem of the Day!

C Circle important numbers.

U Underline the question.

B Box any maths action words.

E Evaluate the steps to take.

S Solve and check. (Does it make sense?)

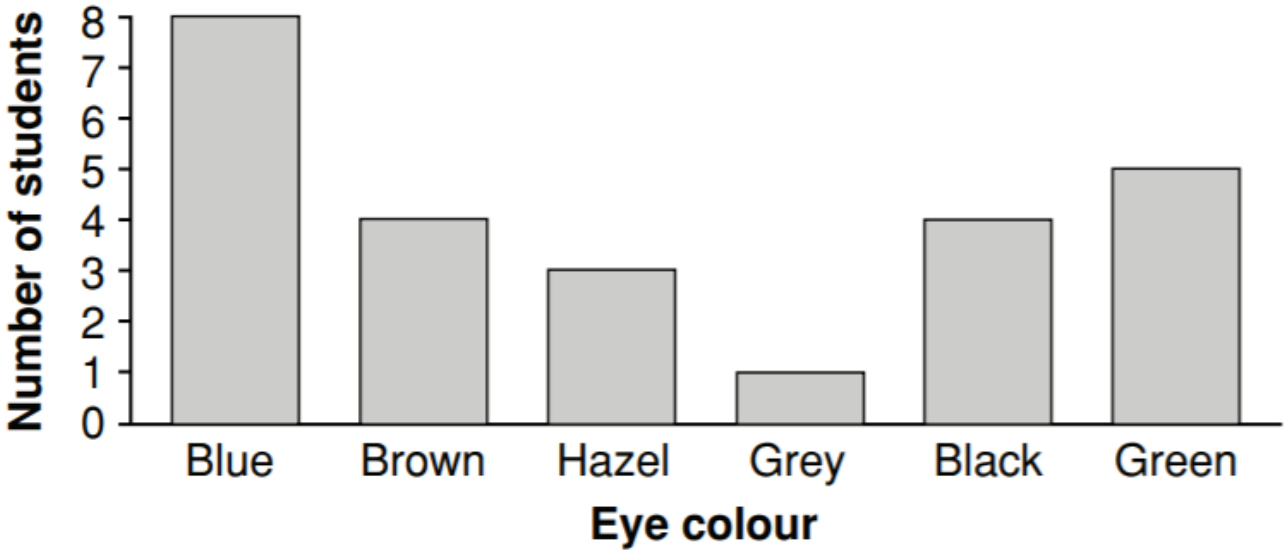

The graph below shows the number of students with each eye colour in Mrs Smith's class.

Which statement is true?

- ◯ More students have brown eyes than black eyes.
- ◯ Less students have hazel eyes than grey eyes.
- ◯ Green is the most common eye colour.
- ◯ Blue is the most common eye colour.

Watch Miss Fedda's video on Seesaw BEFORE completing this activity.

If you cannot access Seesaw, please contact your child's teacher for access to an alternate link.

Inferencing - Picture 1

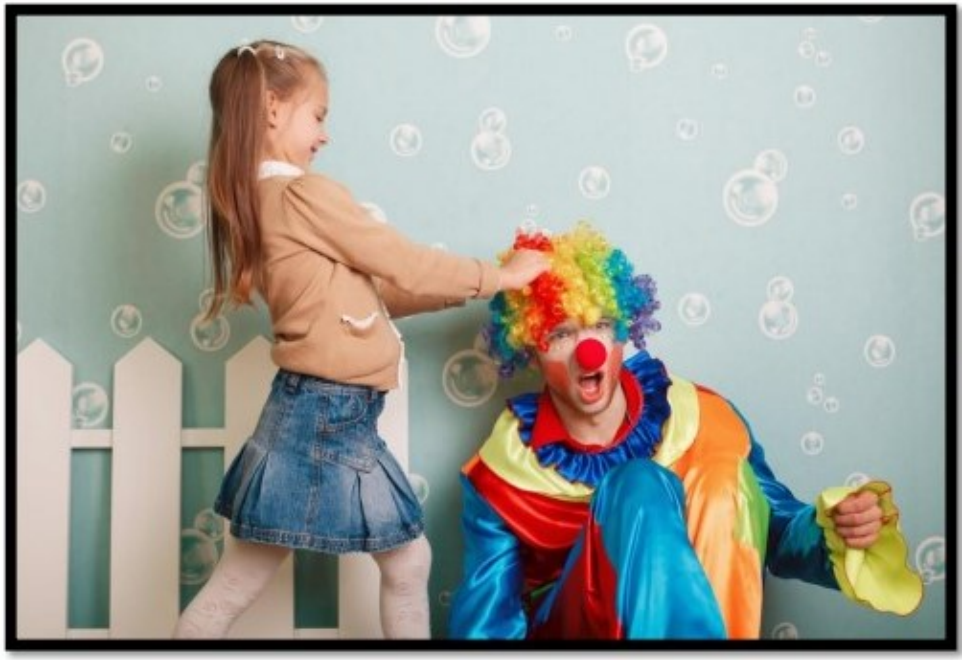

Describe what is happening in this picture.

How is the clown feeling? How do you know?

If the characters in this photo were saying something, what would they be saying.

Inferencing - Picture 2

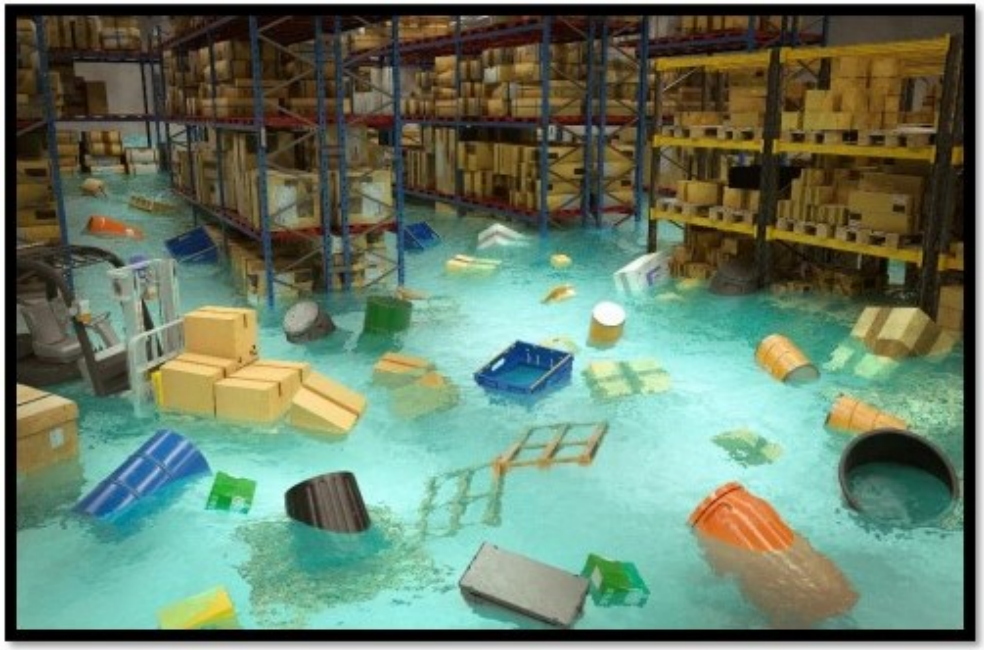

Describe what is happening in this picture.

Who do you think took the picture? Why?

What do you think caused this?

Inferencing - Picture 3

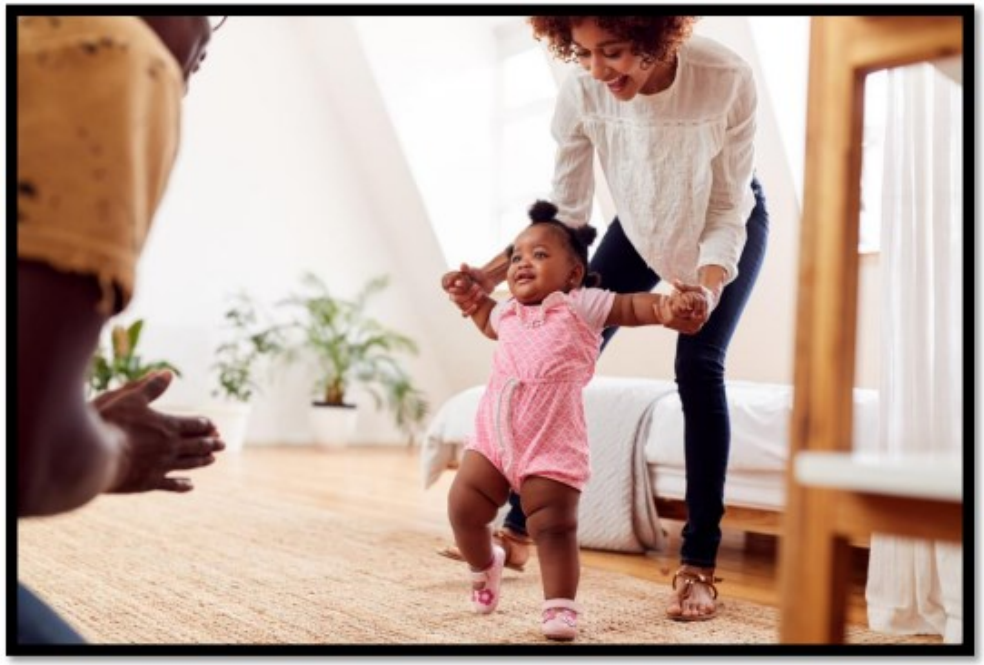

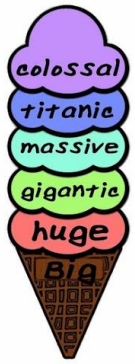

Describe what is happening in this picture.

How are her grownups feeling?

How do you Know?

If the characters in this photo were saying something, what would they be saying.

Writing Week 10
Tuesday - Synonyms

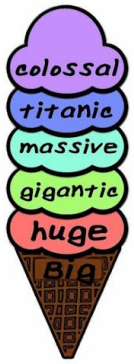

Learning Intention
I am learning about what synonyms are and why they are important

Success Criteria
- ❑ I can improve a sentence by choosing synonyms to make the sentence sound more interesting.

Rewrite the sentences below and replace the underlined words with a more interesting synonym. Remember the meaning of the sentence shouldn't change it should just sound more interesting!

Thesaurus Website https://www.collinsdictionary.com/dictionary/english-thesaurus

1. Billy is wearing a nice jumper today.

_____

2. "Don't go in there! That house looks bad." said Fran.

_____

3. Mel is sad that her favourite toy broke.

_____

4. I am happy that my friend is coming to visit me.

_____

5. The big dinosaur went to find some food.

_____

6. I like going to visit my grandparents little house.

_____

Maths Assessment – Tuesday Week 10

Answer the following addition and subtraction problems

3 + 6 = ____	8 + 9 = ____	17 + 15 = ____
4 + 5 = ____	7 + 6 = ____	19 + 9 = ____
10 - 6 = ____	20 - 9 = ____	50 - 22 = ____
10 - 3 = ____	20 - 6 = ____	50 - 11 = ____

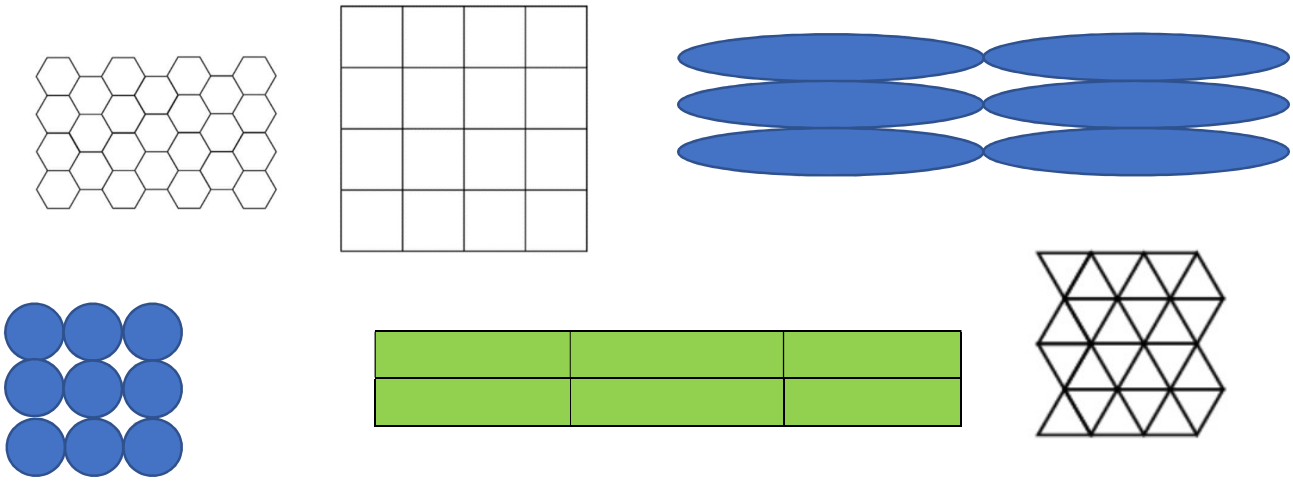

Circle the patterns below that tessellate

Have a look at the graph below and answer the questions

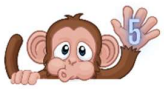

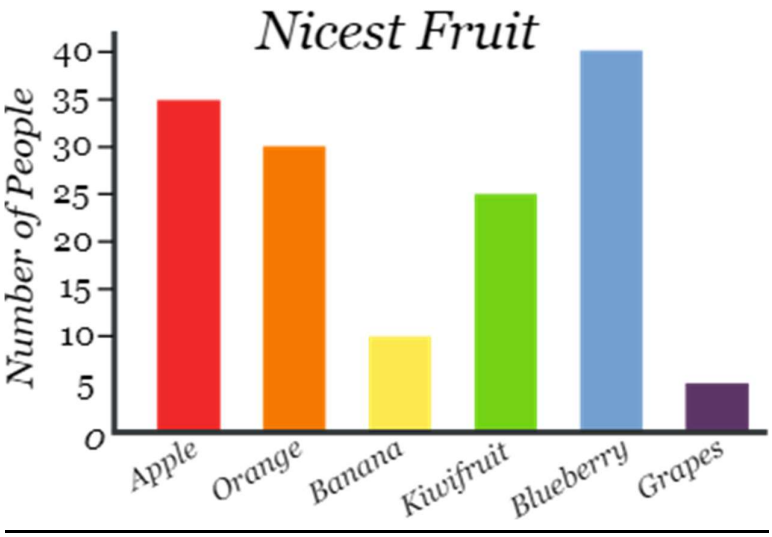

What is the title of the graph? _____

Which fruit is the most popular? _____

Which fruit is the least popular? _____

How many more people would need to like apples so that apples are as popular as blueberries? _____

Answer the area questions below

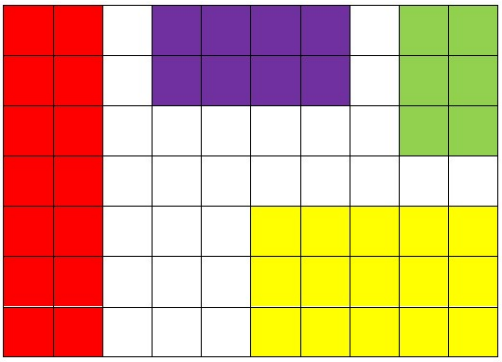

Which colour has the largest area? _____

Which colour has the smallest area? _____

How many squares cover the red shape? _____

GEOGRAPHY WEEK 10

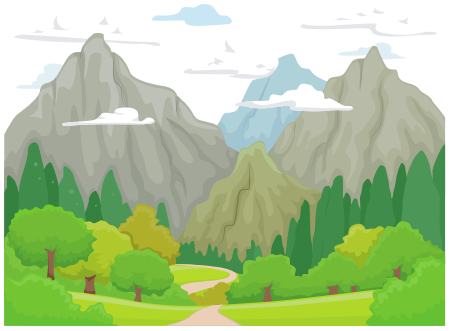

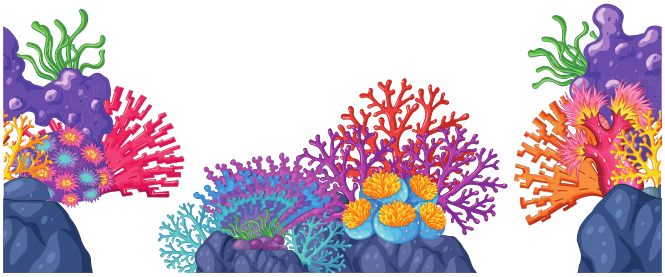

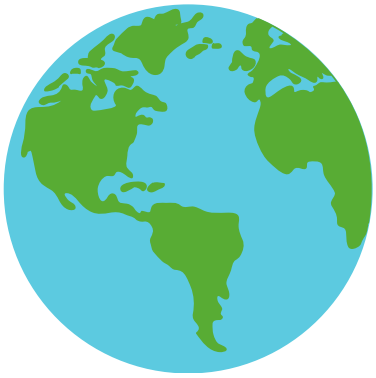

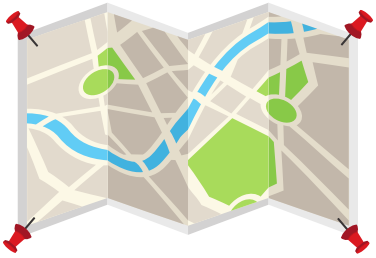

This week you will complete an assessment demonstrating what you have learnt throughout Term 3.

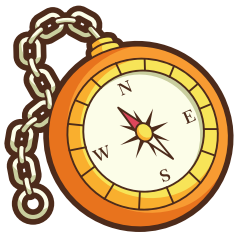

Go to the following link to complete the assessment

https://forms.office.com/r/6eMc0TCXdw

WEDNESDAY

What's Planned Today?

Teacher for a Day

Assignment

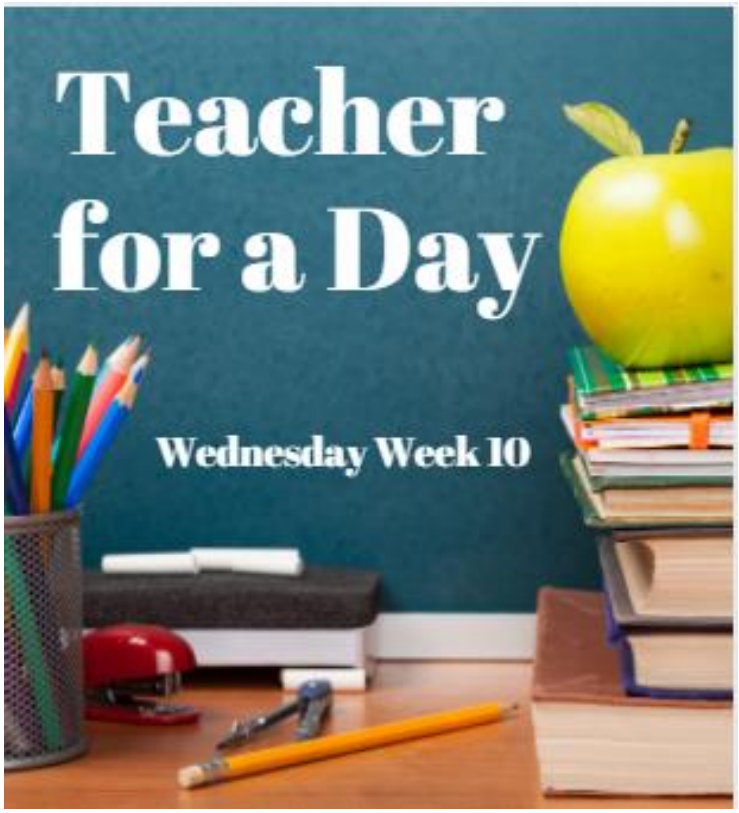

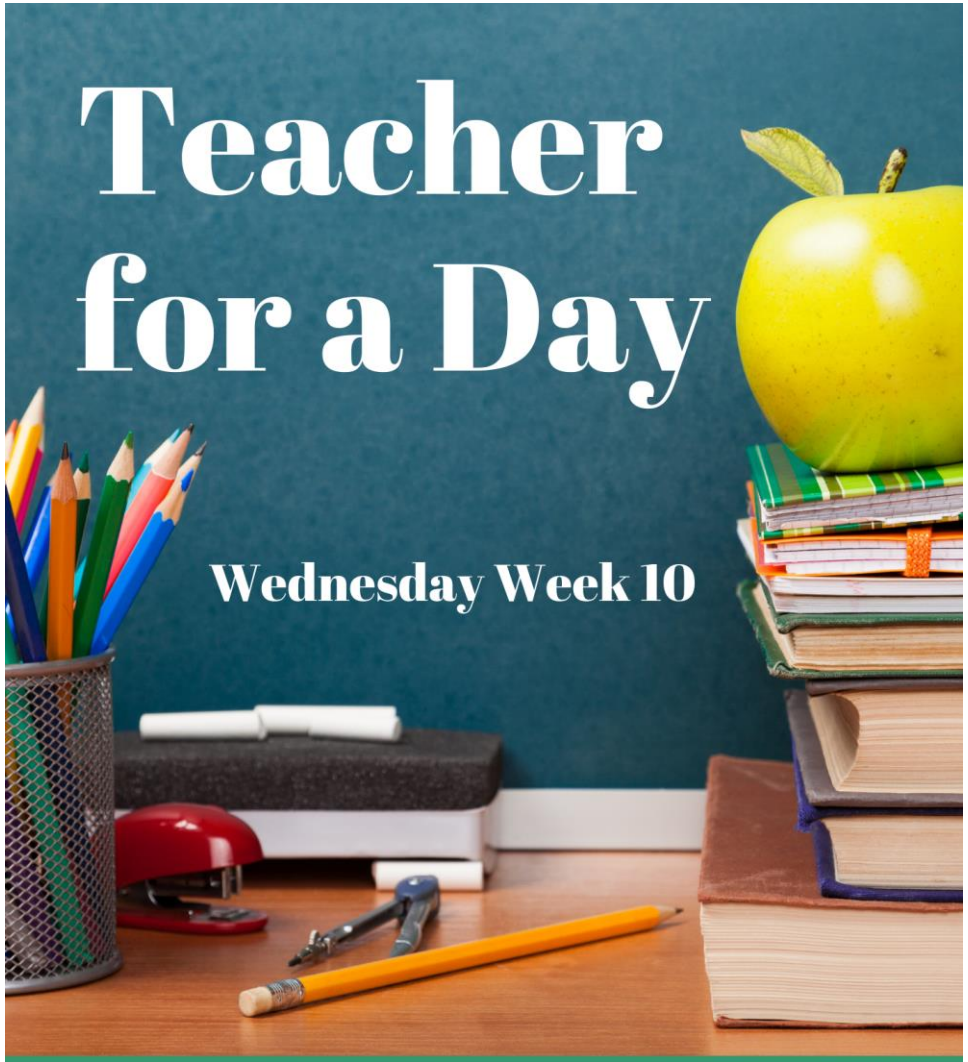

TODAY YOU WILL BE A TEACHER FOR THE DAY! YOUR MISSION IS TO TEACH YOUR TEACHER ABOUT SOMETHING YOU ARE AN EXPERT IN! SEE THE NEXT PAGE FOR ALL OF THE INFORMATION NEEDED TO COMPLETE YOUR ASSIGNMENT!

Your Mission:

Teach your teacher about something you are an expert in. You could choose anything!

Some ideas include:

- How to build something in Minecraft
- How to make a bracelet
- How to make the best paper plane ever
- How to count to 10 in another language
- How to do a dance or an artwork
- How to cook something

Use the checklist to make sure you have completed each part of the assignment before you submit it on Seesaw. This is your only activity for today so we expect that you put in lots of effort to produce something you are really proud of! This should take you about the same amount of time that your home learning usually takes you each day.
The teachers will look at everyone's assignments and choose our 5 favourite teacher for a day lessons submitted to share with the entire stage! Good luck! We can't wait to see what you teach us!

TEACHER FOR A DAY

Part 1

Learning Intention:

Success Criteria

- ❑
- ❑

Assignment Checklist

- ❑ Learning Intention and Success Criteria
- ❑ A demonstration video
- ❑ A practise activity
- ❑ A WAGOLL
- ❑ Teacher Dress Up

Learning intentions tell us what it is that we will be learning about. What should your teacher know how to do by the end of the lesson?
An example learning intention is 'You are learning to tie your shoelaces using bunny ears'

Success criteria tell us what you will be looking for as the teacher. It tells us exactly what we need to do to show we have achieved the learning intention.
An example success criteria is

- You can tie your shoe laces tightly so they don't come undone
- You can tie your shoe laces in less than 20 seconds

TEACHER FOR A DAY

Part 2

Upload your demonstration video here

If you completing this activity in the paper pack send your video to your teacher via the message function on Seesaw

Assignment Checklist

- ❑ Learning Intention and Success Criteria
- ❑ A demonstration video
- ❑ A practise activity
- ❑ A WAGOLL
- ❑ Story Time
- ❑ Teacher Dress Up

Demonstration Videos

Think about all the different videos you have watched that your teachers have made for you over the last term during home learning. There are lots of ways you could present your video. You can stand in front of the camera and talk and teach or you might film your hands making and doing. You might put together some slides to teach your lesson and voice record your teaching over the top of them. Aim for a video that is between 5 and 15 minutes!

TEACHER FOR A DAY

Part 3

Practise makes perfect!

Assignment Checklist

- ❑ Learning Intention and Success Criteria
- ❑ A demonstration video
- ❑ A practise activity
- ❑ A WAGOLL
- ❑ Story Time
- ❑ Teacher Dress Up

Practice Activity

Create your practice activity in the box above. You can add more pages if you need to!

A practise activity will give your teacher a chance to practise what you taught them in your video! You might get them to match some things, write something down, answer some questions, draw a picture. Think about all the practise activities you have done this term and have a go at making one for your lesson!

TEACHER FOR A DAY

Part 4

Upload your WAGOLL here

Assignment Checklist

- ❑ Learning Intention and Success Criteria
- ❑ A demonstration video
- ❑ A practise activity
- ❑ A WAGOLL
- ❑ Story Time
- ❑ Teacher Dress Up

WAGOLL

This stands for - What a good one looks like!

Upload an example for your teacher of what it looks like to do your lesson and task really well! This is your chance to show us how good you are at what you are trying to teach us! You could upload a video or photo - whatever shows off your final product the best!

TEACHER FOR A DAY

Part 5

Story Time

1.

2.

Assignment Checklist

- ❑ Learning Intention and Success Criteria
- ❑ A demonstration video
- ❑ A practise activity
- ❑ A WAGOLL
- ❑ Story Time
- ❑ Teacher Dress Up

Story Time

All teachers love to read book to their students! You wouldn't be a real teacher for the day if you didn't read a book. Choose your favourite book and read it like you are a teacher reading to their class. Upload the video of yourself reading and pop it in the box above. You can also write 2 comprehension questions to ask your teacher about your book. It could be about things that happened in the book or how they felt about the book!

TEACHER FOR A DAY

Part 6

Teacher Dress Up

Assignment Checklist

- ❑ Learning Intention and Success Criteria
- ❑ A demonstration video
- ❑ A practise activity
- ❑ A WAGOLL
- ❑ Story Time
- ❑ Teacher Dress Up

Dress Up

Its Wacky Wednesday today and you are encouraged to dress up as a teacher! Upload your photo of your teacher dress up in the box!

THURSDAY

What's Planned Today?

Reading

Writing

Maths

PE

A PERSON WHO NEVER MADE A MISTAKE, NEVER TRIED ANYTHING NEW

Albert Einstein

Boggle

l	o	s	t
h	s	u	p
e	n	c	k
v	q	u	i

For your learning warm up today, we are going to play boggle.

Use the letters on the boggle board to make as many words as you can.

For an tricker challenge, you can try to make words by only using letters that are touching each other.

Put your words here

I made _____ words.

Maths Word Problem of the Day!

C Circle important numbers.

U Underline the question.

B Box any maths action words.

E Evaluate the steps to take.

S Solve and check. (Does it make sense?)

Some children were asked to name their favourite sport. The table below shows their responses.

Favourite sport	Number of students
Basketball	𝍸 𝍸 𝍸 𝍸 ||
Tennis	𝍸 𝍸
Hockey	𝍸 𝍸 𝍸

How many children were asked this question altogether?

Watch the video Lily and the Snowman on Seesaw BEFORE completing this activity.

If you cannot access Seesaw, please contact your child's teacher for access to an alternate link.

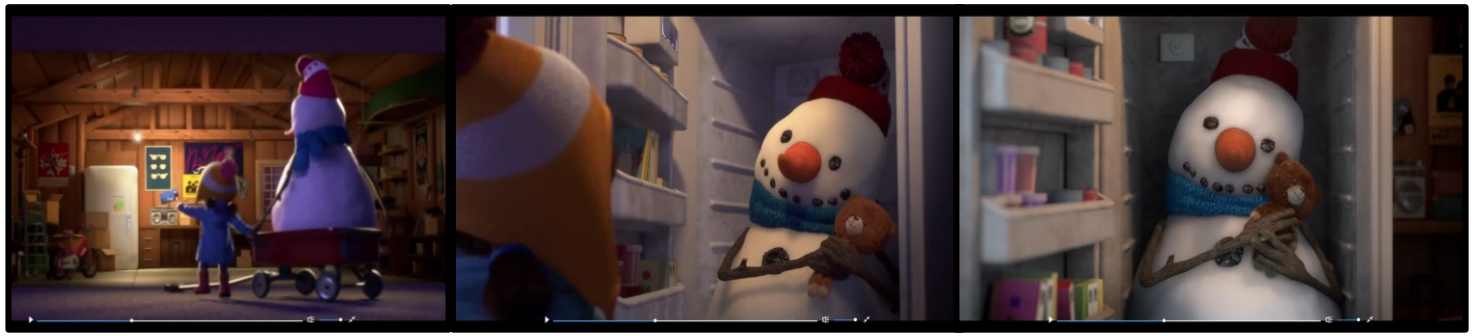

Lily and the Snowman

Stage 1 Reading - Week 10 Thursday

Why did Lily decide to put the snowman in the freezer?

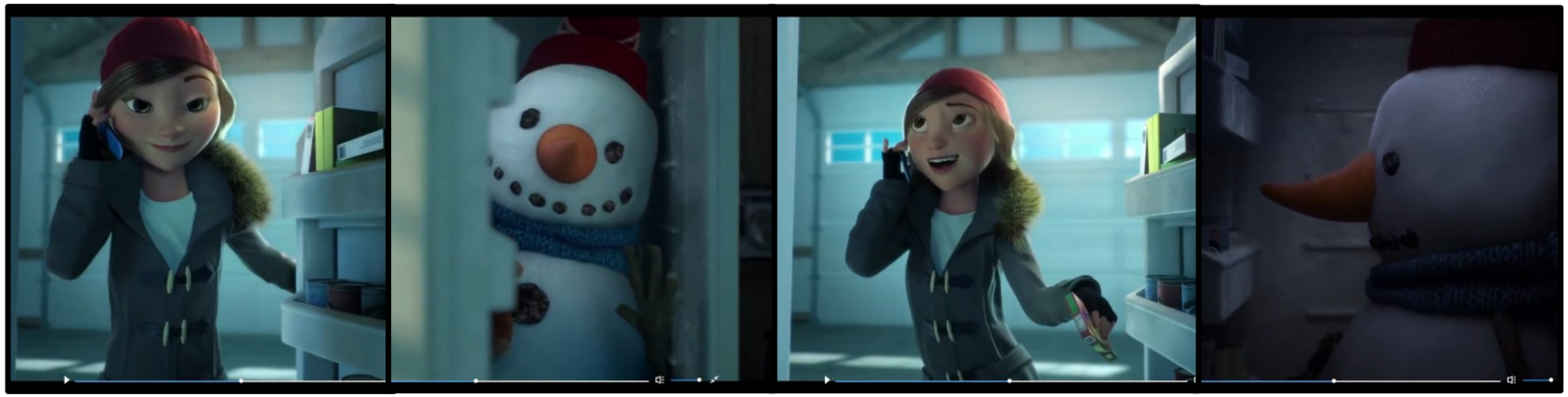

How do you think the snowman feels in this picture? What clues help you know this?

Stage 1

Reading

Week 10

Thursday

Lily and the Snowman

How has Lily changed? How does she feel about the snowman now?

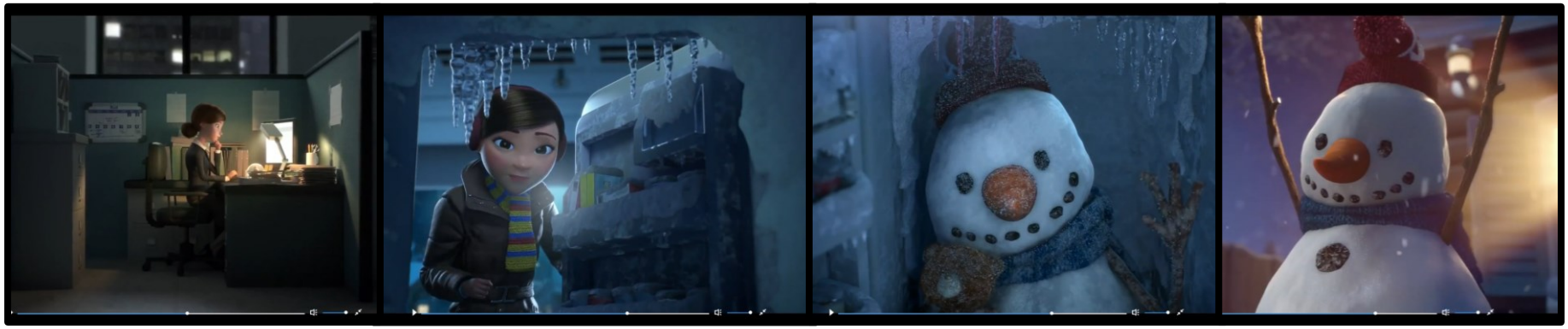

How do you think the snowman feels? What does his body language tell us?

Lily and the Snowman

Stage 1 Reading - Week 10 Thursday

What has changed in Lily's life? Why was she so busy?

How do you think the snowman feels now?

Writing Week 10
Thursday - Antonyms

Learning Intention

I am learning about what antonyms are and why they are important

Success Criteria

- ❑ I can participate in the lesson
- ❑ I can match common antonyms
- ❑ I can recognise and sort synonyms and antonyms

Part of this lesson has been recorded. Please head to Seesaw to view the lesson video or ask your teacher for an alternate link

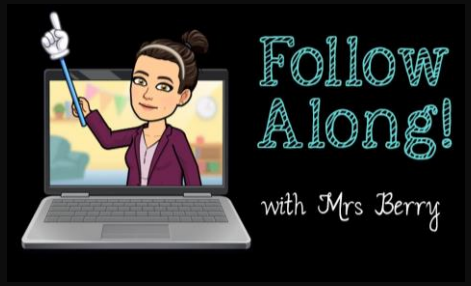

REC

Antonym Matching

Draw a line to match the antonyms.

hot	small
big	fast
open	sour
sweet	cold
slow	empty
full	closed

Writing Week 10
Thursday - Antonyms

Learning Intention
I am learning about what antonyms are and why they are important

Success Criteria
- ❑ I can participate in the lesson
- ❑ I can match common antonyms
- ❑ I can recognise and sort synonyms and antonyms

A synonym is a word that has the SAME or SIMILAR meaning to another word

An antonym is a word that is the OPPOSITE of another word

Complete the activity to show that you understand the difference between synonyms and antonyms

Strawberry Synonyms and Antonyms

Colour the synonyms 'ripe' red. Colour the antonyms 'unripe' green.

hot cold	big large	start begin	early late	sleepy tired
full empty	sick ill	fast slow	scared afraid	down up
open closed	happy sad	yell shout	angry mad	smile grin
first last	correct true	run sprint	rich poor	small tiny
stinky smelly	win lose	soft hard	young old	wet dry

Maths Assessment – Thursday Week 10

Circle half of the objects in each group

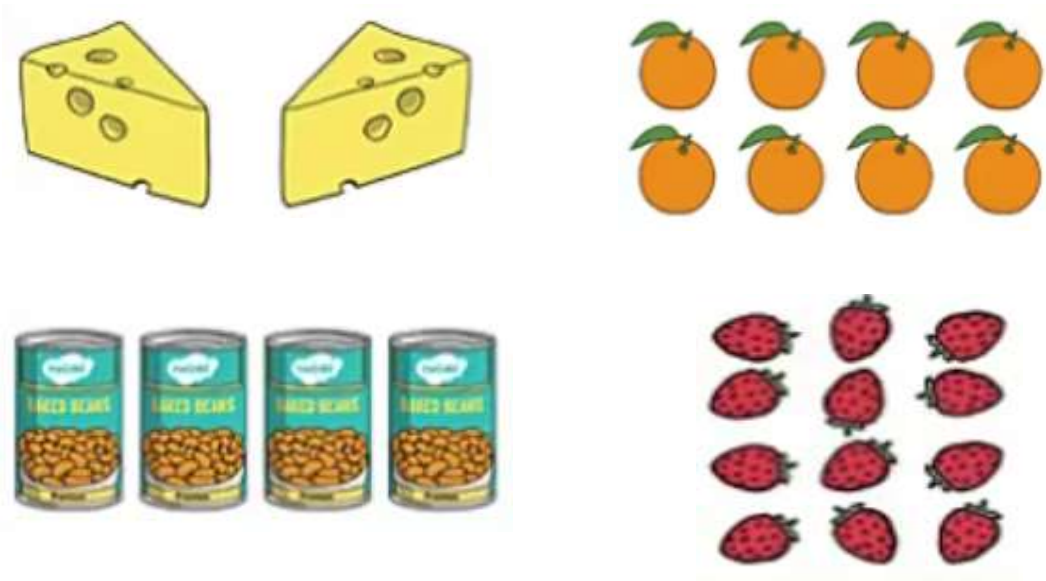

Draw a line through each shape/object to cut them into two halves

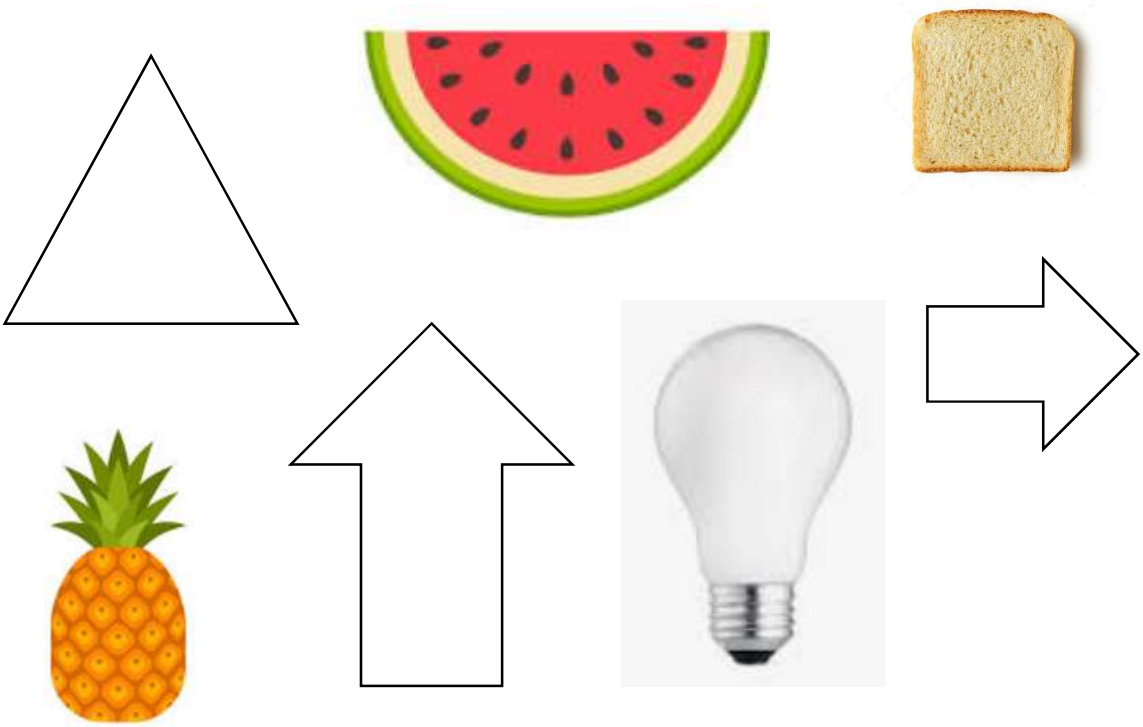

Identify each of the shapes below

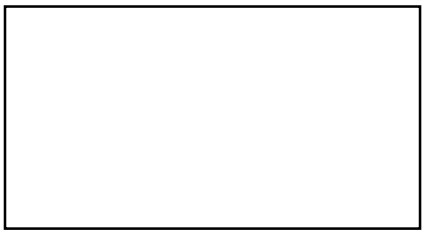

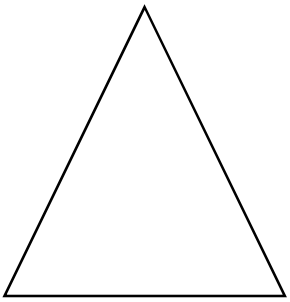

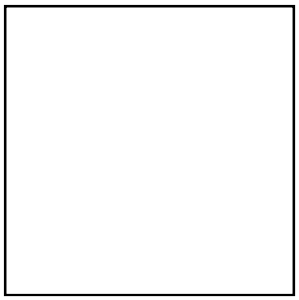

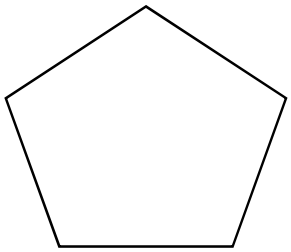

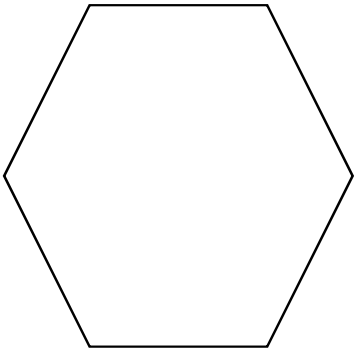

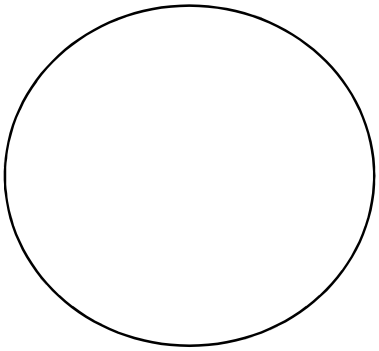

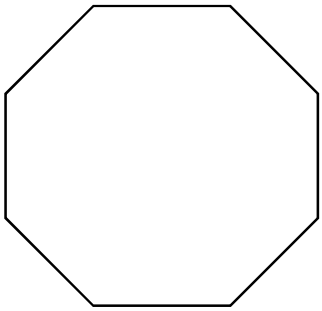

Colour the rectangle red

Colour the square blue

Colour the circle yellow

Colour the pentagon purple

Colour the hexagon green

Colour the octagon pink

Colour the triangle black

Is the shape below cut into half?

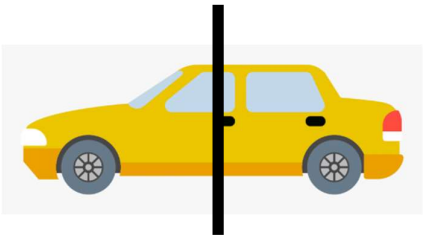

Why do you think it is or isn't cut in half?

Sport Week 10

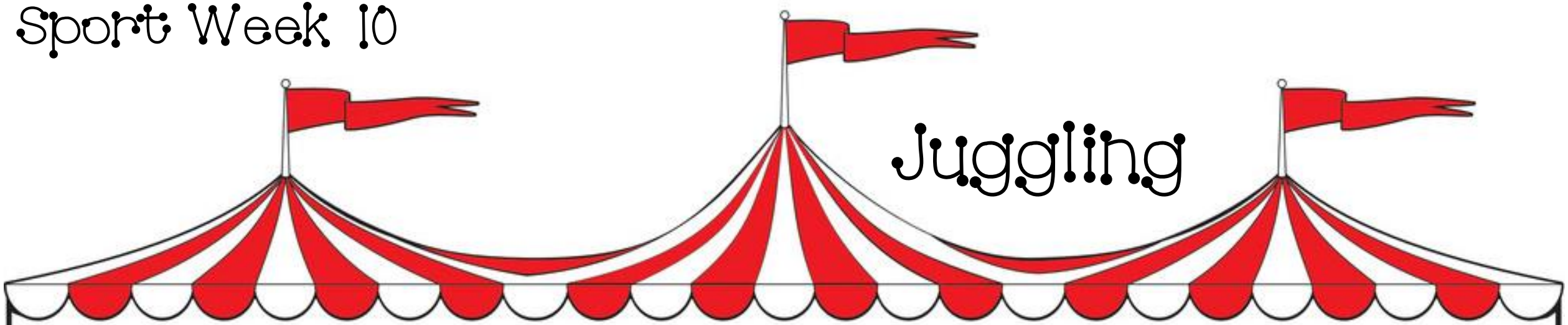

Juggling

Watch the video of expert jugglers and answer the questions
https://www.youtube.com/watch?v=VpktwUog_kQ

What do think you need to be good at to be able to juggle?

Which juggler/s was your favourite and why?

Practice the fundamental movement skill of throwing and catching by following the 6 step video challenge to learnt to juggle!

Video 1 Steps 1-3
https://www.youtube.com/watch?v=j00YAvxJCxg

Video 2 Steps 4-6
https://www.youtube.com/watch?v=lYby9w-3vpY

Post a video of yourself trying to juggle!

FRIDAY

What's Planned Today?

Reading

Writing

Maths

Creative and Performing Arts

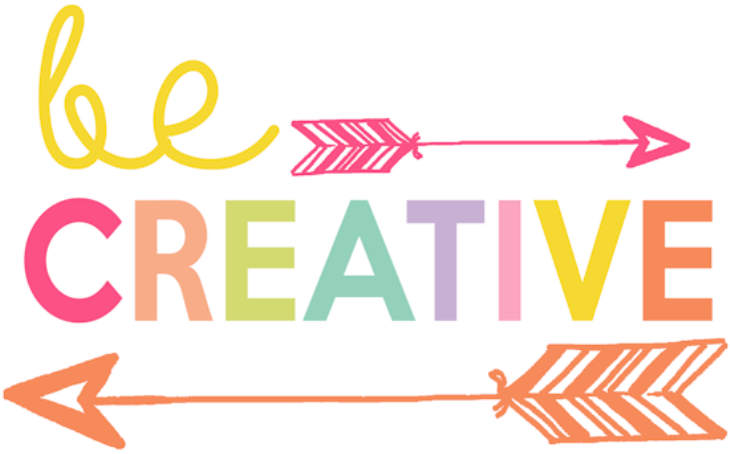

Boggle

a	c	f	K
b	e	j	m
d	h	i	p
h	l	n	o

For your learning warm up today, we are going to play boggle.

Use the letters on the boggle board to make as many words as you can.

For an tricker challenge, you can try to make words by only using letters that are touching each other.

Put your words here

I made _____ words.

Maths Word Problem of the Day!

C Circle important numbers.

U Underline the question.

B Box any maths action words.

E Evaluate the steps to take.

S Solve and check. (Does it make sense?)

A farmer collects 24 eggs from his hen house.

To count the eggs he puts them into groups of 3.

Which of the following shows the 24 eggs in groups of 3?

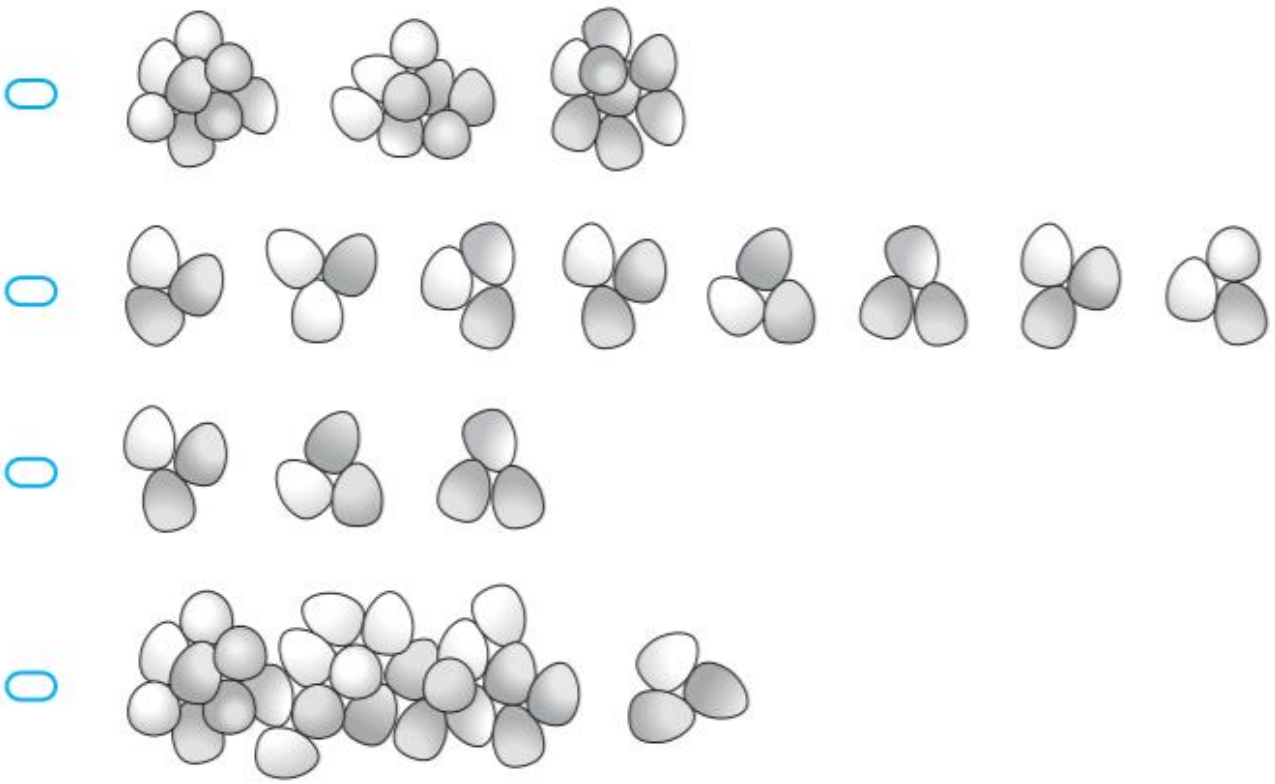

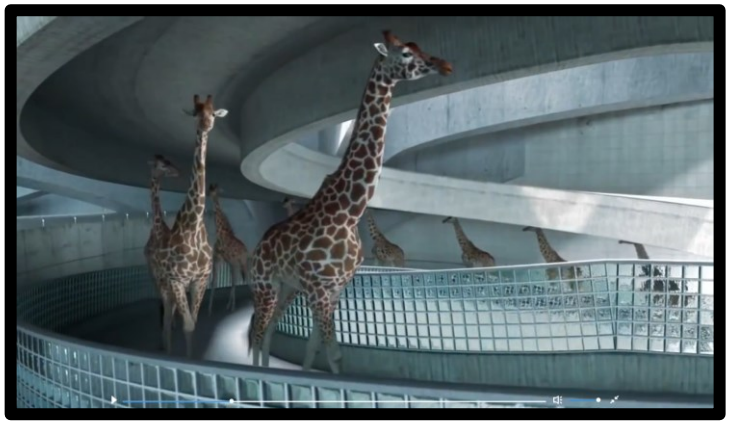

High Diving Giraffes

Watch PART 1 of High Diving Giraffes on Seesaw BEFORE completing this activity.

If you cannot access Seesaw, please contact your child's teacher for access to an alternate link.

Where do you think the giraffes are going?

What do you think all the giraffes are going to do next?

Stage 1 Reading - Week 10 Friday

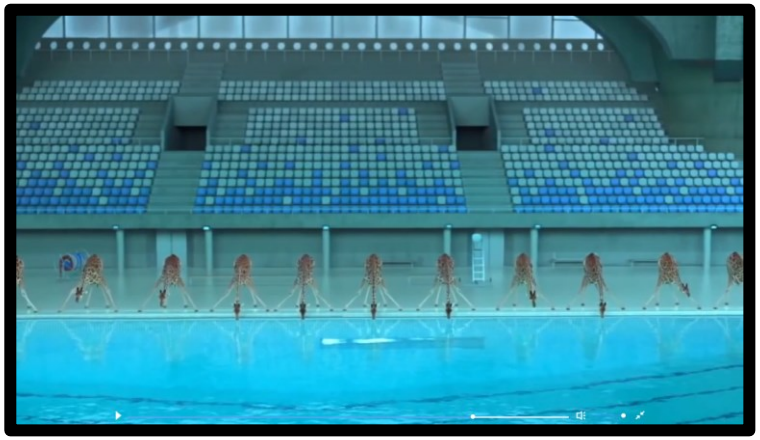

High Diving Giraffes

Watch PART 2 of High Diving Giraffes on Seesaw BEFORE completing this activity.

If you cannot access Seesaw, please contact your child's teacher for access to an alternate link.

Stage 1 Reading - Week 10 Friday

What was your favourite part of the short film?

What surprised you the most?

Fun Friday Writing
Caption This!

- Your teachers have been busy this week doing some amazing things! You job is to look at the picture of each of the teacher's on the next page and write one interesting sentences to go with the picture.
- Remember that we have been learning about synonyms and you should be using really interesting words not boring ones!
- Your sentences can be silly and funny but they still need to make sense!
- Make sure you have all of your sentence punctuation and you have carefully checked your spelling!

Mrs Berry

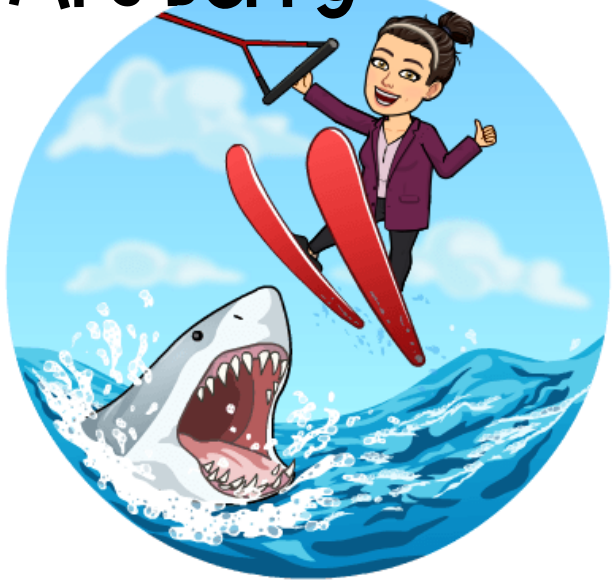

Miss Fedda

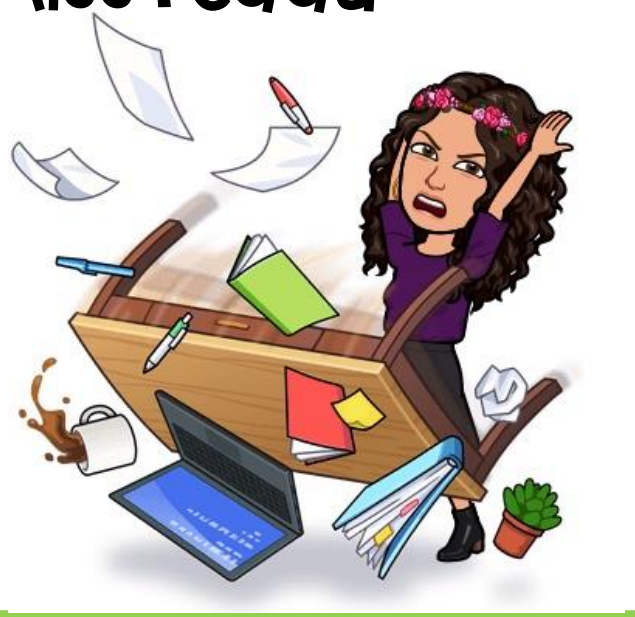

Miss Urry

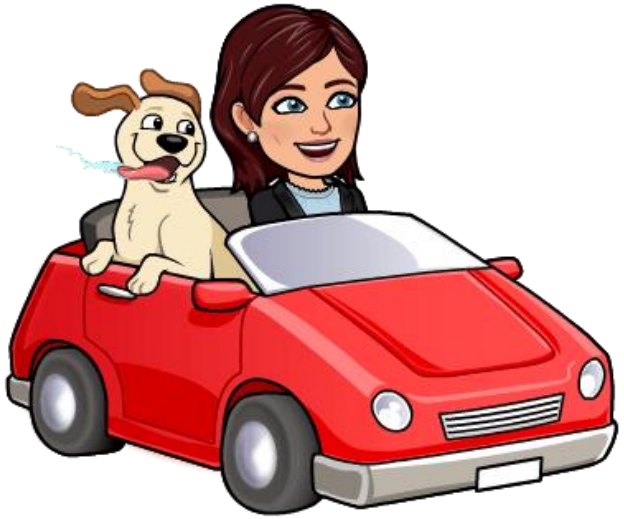

Mr Fairbairn

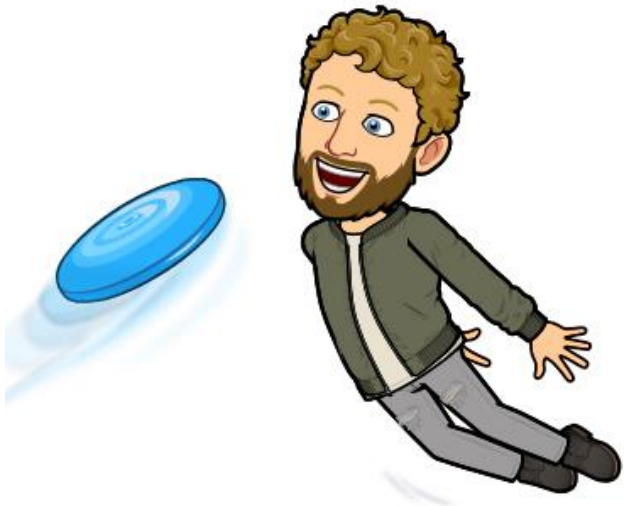

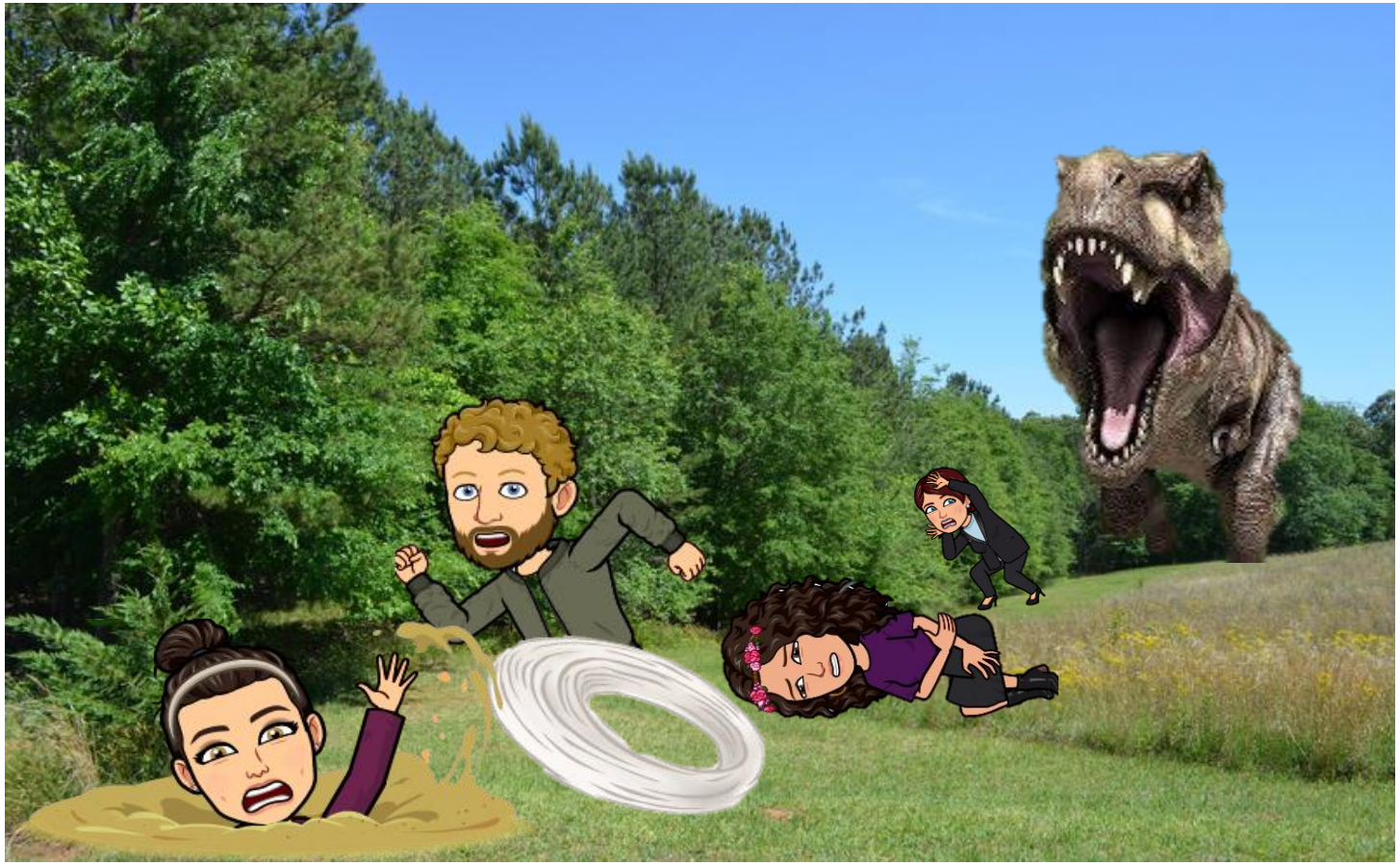

Write a few sentences or even a whole story to go with this picture. We will choose our favourite from each class to share with the stage!

Success Criteria

- ❑ I have used interesting synonyms not boring words
- ❑ I have checked I have all my punctuation and my spelling carefully

Maths Assessment – Friday Week 10

Answer the questions below

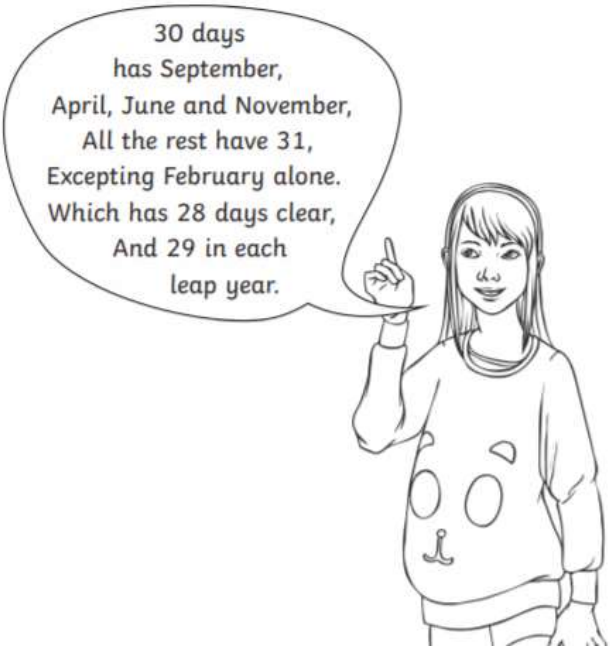

	Number of days
January	
February	
March	
April	
May	
June	
July	
August	
September	
October	
November	
December	

Look at the months above and write the 3 months that make up each season. The first month of summer is written for you.

Summer – December

Autumn -

Winter -

Spring -

Division

Arrange 10 balls into 2 equal groups in the box below.

How many balls are in each group? _____

Arrange 12 balls into 3 equal groups in the box below.

How many balls are in each group? _____

Arrange 15 balls into 2 equal groups in the box below.

Could you do this? If not, how many balls were left over? _____

Art Week 10

Spring is in the air, the sun is shining and it's a great time to get outside in the fresh air. Go in to the garden or on a walk and collect objects such as, leaves, flowers, grass, sticks, twigs, feathers, small pebbles or rocks, shells etc.
Create a mandala, picture or artwork with what you've collected.

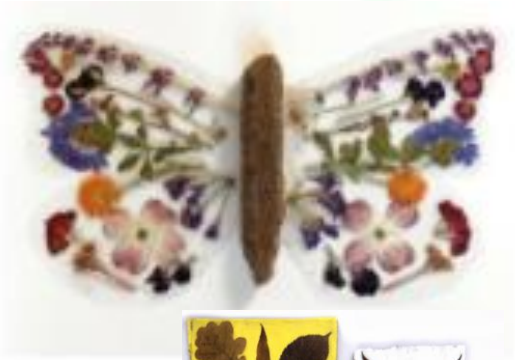

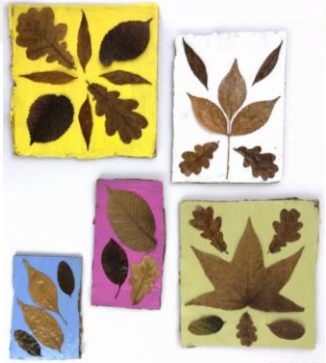

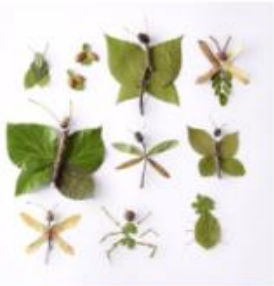

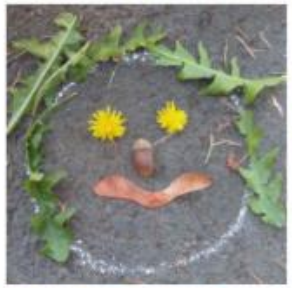

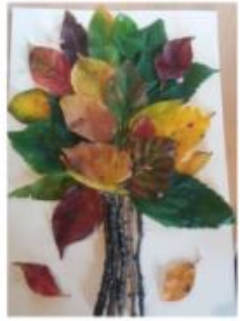

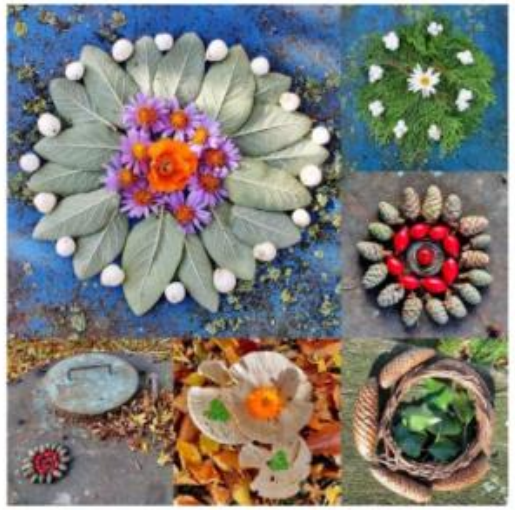

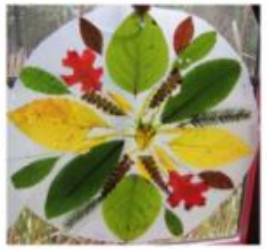

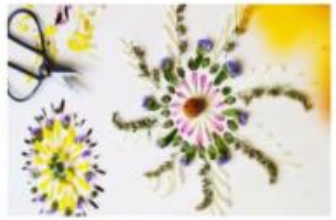

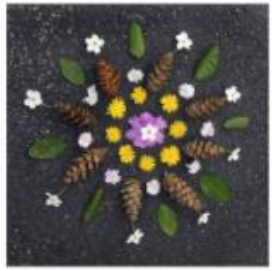

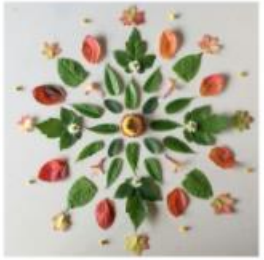

There are some inspiration pictures on this page to help you with ideas.
When you have created your masterpiece take a photo and post it to Seesaw